NAME _____ DATE _____

WAYS TO MAKE 9!

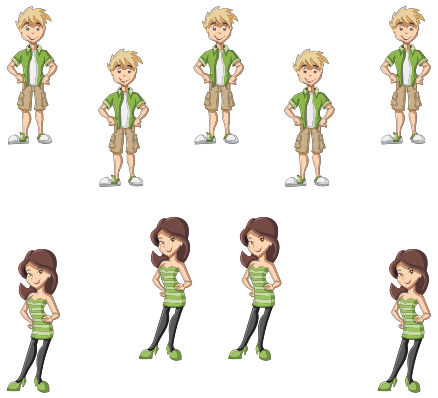

Use the picture to help you write all of the different ways to make 9.

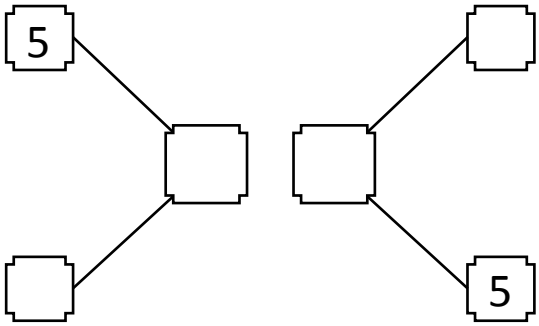

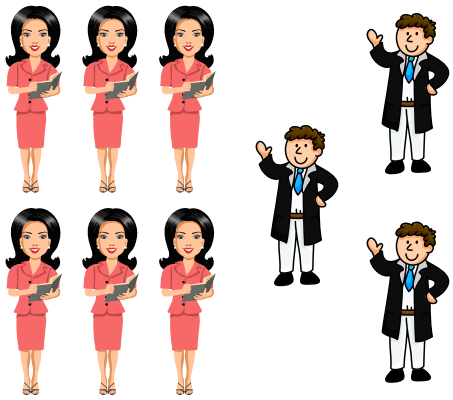

☐ + 4

4 + ☐

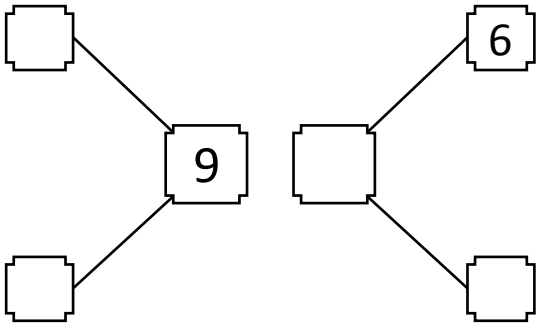

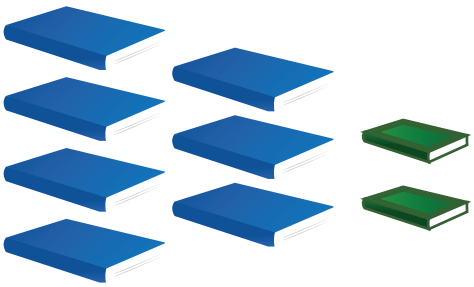

6 + ☐

☐ + 6

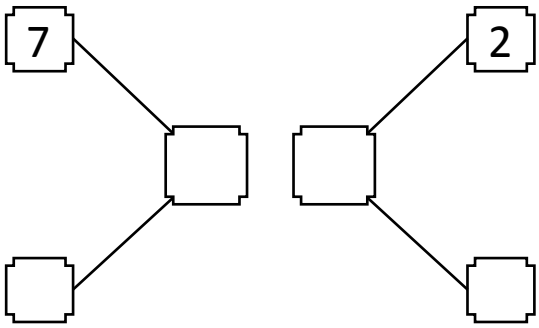

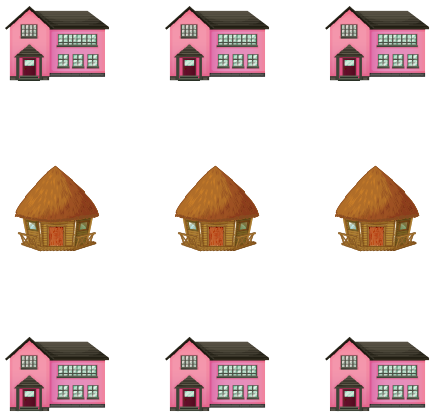

☐ + 2

2 + ☐

☐ + 3

3 + ☐

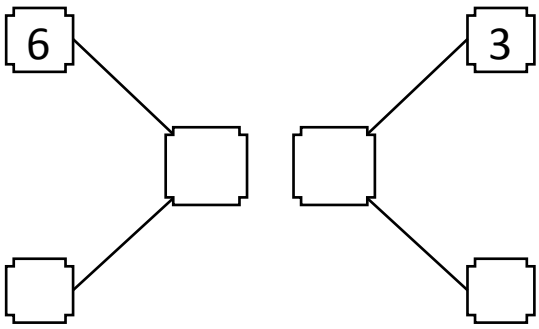

edubuzzkids.com © 2013. All Rights Reserved.